R (Read the problem carefully.)

Brownies take 45 minutes to bake. Pizza takes half an hour less than brownies to warm up. How long does pizza take to warm up?

D (Draw a picture.)

W (Write and solve an equation.)

©2018 Great Minds®. eureka-math.org

W (Write a statement that matches the story.)

©2018 Great Minds®. eureka-math.org

Name _____ Date _____

1. Fill in the missing numbers.

60, 55, 50, _____, 40, _____, _____, _____, 20, _____, _____, _____, _____

2.

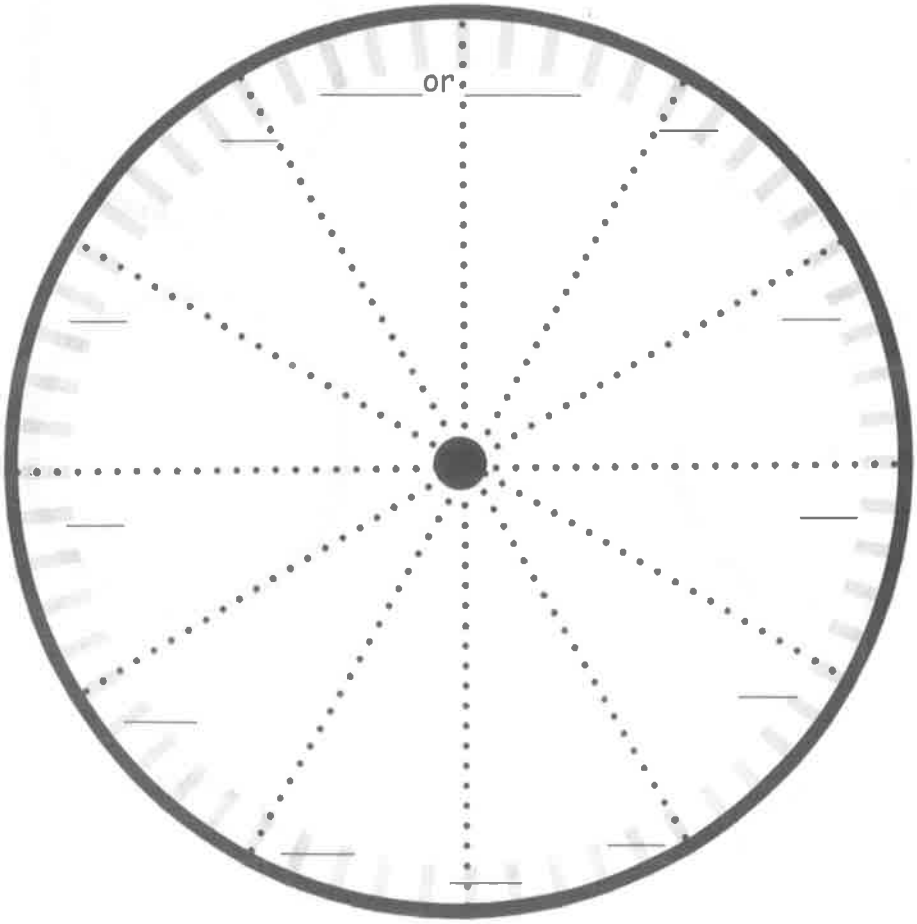

Fill in the missing numbers on the face of the clock to show the minutes.

©2018 Great Minds®. eureka-math.org

3. Draw the hour and minute hands on the clocks to match the correct time.

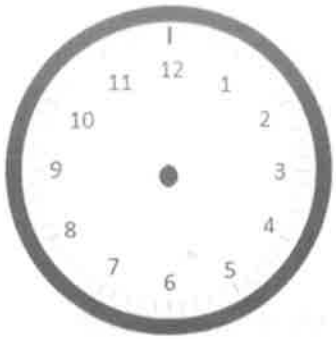

3:05

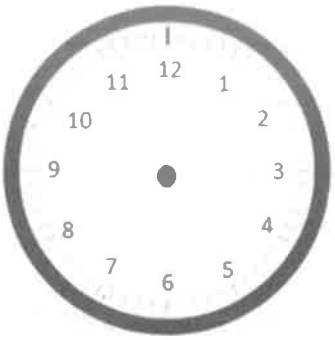

3:35

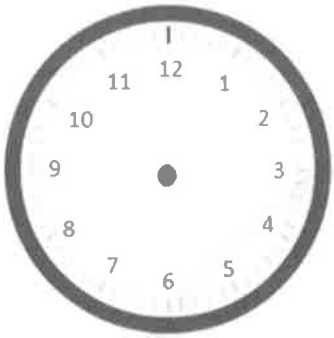

4:10

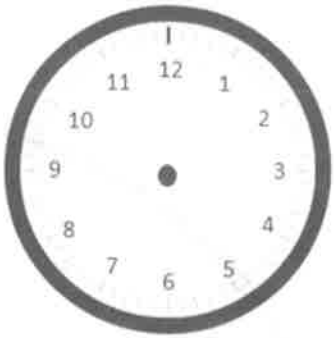

4:40

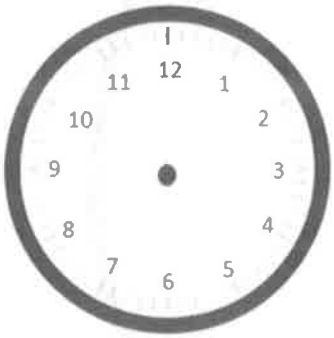

6:25

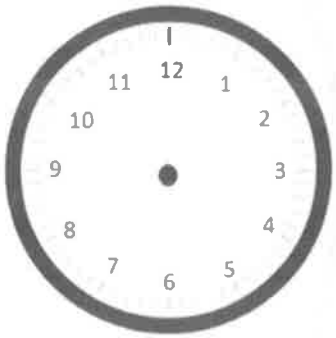

6:55

4. What time is it?

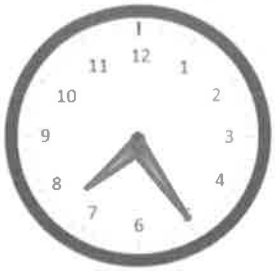

_____

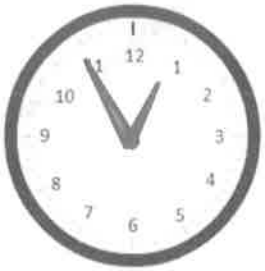

_____

EUREKA MATH™

©2018 Great Minds®. eureka-math.org

Name _____ Date _____

Draw the hour and minute hands on the clocks to match the correct time.

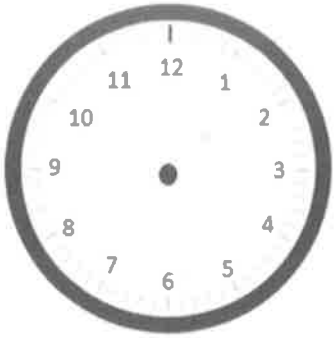

12:55

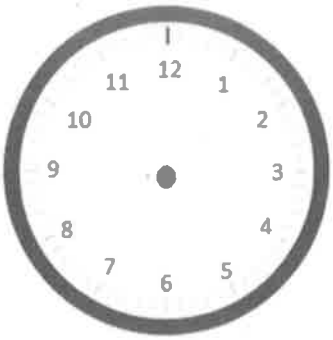

5:25

©2018 Great Minds®. eureka-math.org